The Math Dugout - Worksheet

DATA DISTRIBUTION

Useful Videos – Coming Soon!

EXERCISE 1

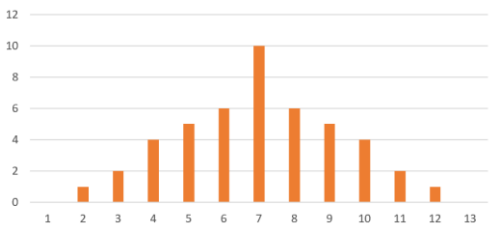

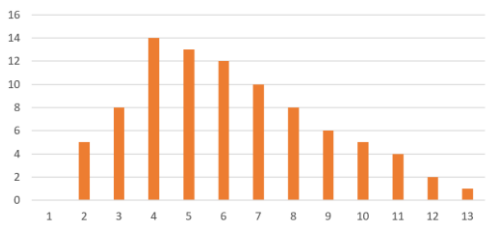

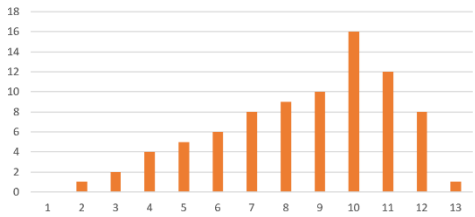

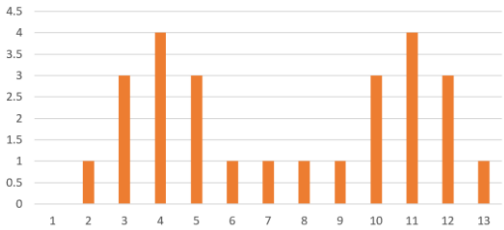

– Decide if the following data sets are symmetrical, positively skewed, negatively skewed, or bimodal.

EXERCISE 2 – The following data set comes from asking a class of 10 students how many siblings they have.

{ 0 , 1 , 1 , 1 , 2 , 2 , 2 , 2 , 2 , 2 , 3 , 3 , 3 , 4 , 5 , 6 , 7 }

(a) Organise the data into a frequency table.

(b) Plot the data as a column graph. Be sure to label your axis and give the graph a title!

(c) Describe the distribution of the data.